Name **Answers!** Date _____ Period _____

DIRECTIONS: For #1-4, name the quadrant in which the points lie. Write your answers in the provided blanks using Roman numerals.

1. $(3, 5)$ **I**

2. $(-3, -5)$ **III**

3. $(-3, 5)$ **II**

4. $(3, -5)$ **IV**

DIRECTIONS: For #5-7, find the slopes of the lines passing through the given points. Show all work. Write your answers in the provided blanks.

5. $(-3, 5), (6, 2)$ $-\frac{1}{3}$

6. $(-8, -3), (-5, 18)$ **7**

7. $\left(\frac{1}{3}, \frac{5}{4}\right), \left(\frac{4}{3}, \frac{11}{4}\right)$ $\frac{3}{2}$

DIRECTIONS: For #8-10, determine whether the lines from #5-7 (respectively) are **rising**, **falling**, **horizontal**, or **vertical**. Write the entire word in the provided blanks.

8. **falling**

9. **rising**

10. **rising**

DIRECTIONS: For #11-12, accurately describe the relationship between Line 1 & Line 2 as **parallel**, **perpendicular**, or **neither**. Write the entire word in the provided blanks.

11. Line 1: through $(0,8)$ and $(-6, 0)$
Line 2: through $(-7, 9)$ and $(-3, 6)$ **Perpendicular**

12. Line 1: through $(-8, -2)$ and $(-5, 4)$
Line 2: through $(0, 4)$ and $(1, 6)$ **Parallel**

DIRECTIONS: For #13-14, determine the slopes of the lines on the graphs. Write your answers in the provided blanks.

13.

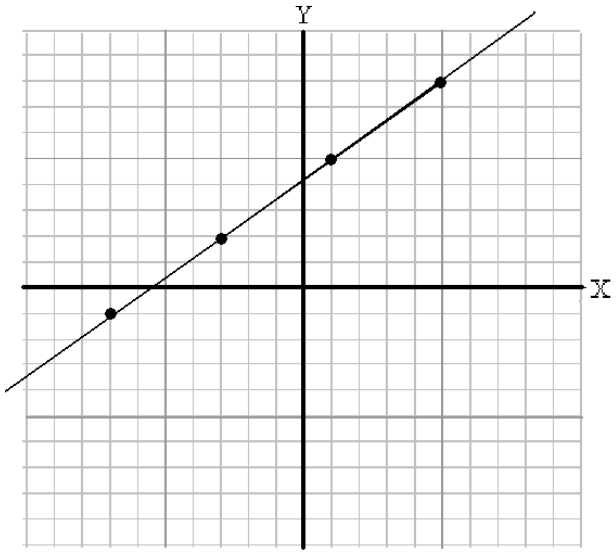

$\frac{3}{4}$

14.

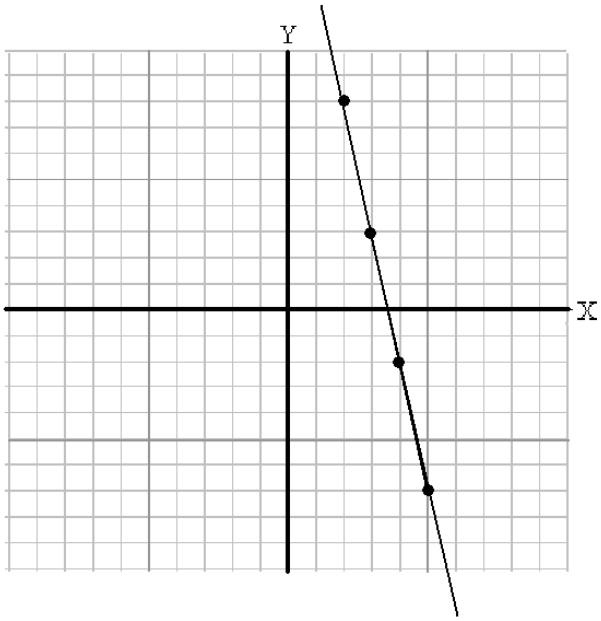

-5

DIRECTIONS: For #15-20, answer the questions. Write your answers in the provided blanks. Be sure to list all intercepts as ordered pairs.

15. What is the slope of the line $4x + 8y = 17$? $-\frac{1}{2}$

16. What is the slope of the line $9x = 4y - 7$? $\frac{9}{4}$

17. What is the slope of the line $y = -3x + 5$? -3

18. What is the slope of the line $3y = 15$? 0

19. What is the x-intercept of the line $2x - 7y = 14$? $(7, 0)$

20. What is the y-intercept of the line $2x - 7y = 14$? $(0, -2)$

DIRECTIONS: For #21-25, use the provided diagrams to accurately graph the given equations. Use a straightedge (such as a ruler) to make your lines. **(Ignore the numbers beside the lines – they are from a previous review sheet)**

21.

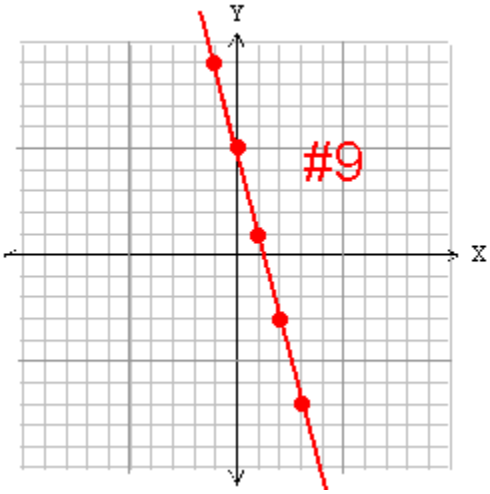

$y = -4x + 5$

22.

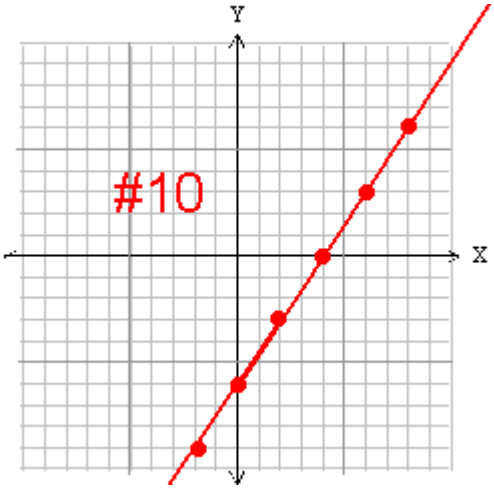

$y = \frac{3}{2}x - 6$

23.

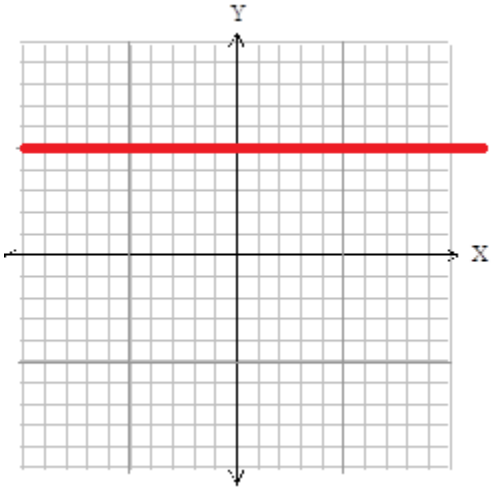

$y = 5$

24.

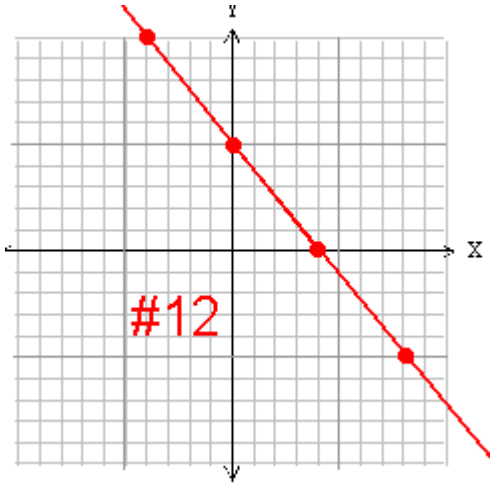

$5x + 4y - 20 = 0$

25.

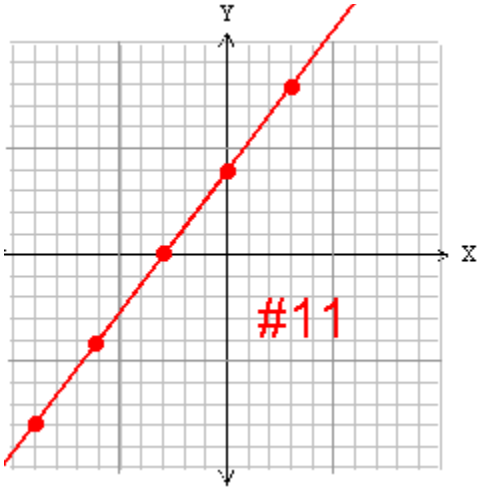

$4x - 3y = -12$

DIRECTIONS: For #26-32, write an equation in **standard form** ($Ax + By = C$) for the lines that are determined by the given information. Show all work.

26. Slope is -2 and
y-intercept is (0, -4)

$\mathbf{2x + y = -4}$

27. Contains (5, 6) and slope is $\frac{2}{3}$

$\mathbf{2x - 3y = -8}$

28. Contains (2, 7) and (-3, 7)

$\mathbf{y = 7}$

29. Contains (5, 7) and (–3, 3)

$\mathbf{x - 2y = -9}$

30. Slope is $-\frac{5}{6}$ and y-intercept is (0, 0)

$\mathbf{5x + 6y = 0}$

31. Contains (1, – 5) and is parallel to the line $y = 2x + 8$

32. Contains (2, 7) and is perpendicular to the line $y = -\frac{1}{6}x + 8$

$\mathbf{2x - y = 7}$

$\mathbf{6x - y = 5}$

<u>DIRECTIONS</u>: For #33, answer the question. Show all work. Remember to label your answer.

33. A ramp to a loading dock will be constructed with a slope of 2%. If the door is 8 feet above ground level, how long should the base of the ramp be?

400 feet